Name_____ Date_____

Activity Sheet #1: Introduction to Energy

Part 1: How many types of energy can you name?

Part 2: Use the PowerPoint slides to fill in the chart below:

Picture	Form of Energy	Picture	Form of Energy
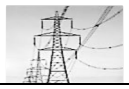		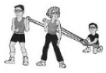	
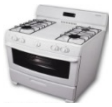		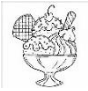	
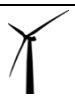		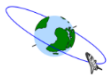	
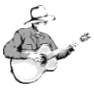		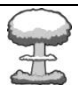	

Part 3: For pictures below, identify the energy transformations in the blanks provided

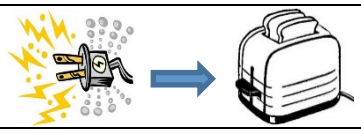		
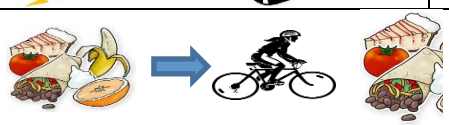		
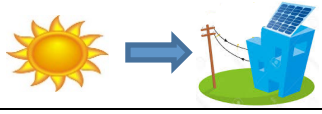		
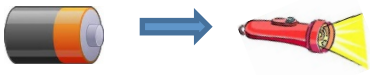		
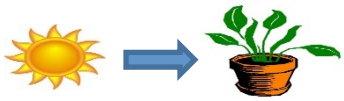		
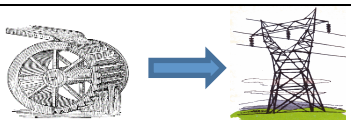		
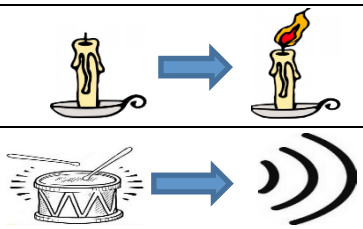		

Part 4: Visit each of the following stations. Make observations of what you see and then explain the form(s) of energy demonstrated

	Station	Observations	Transformation of Energy (can be more than one)
1	**Light Bulb** in flashlight		→
2	**Crank Generator** attached to LED		→
3	**Motor** attached to battery		→
4	**Solar Cell** attached to LED		→
5	**Battery Charger** charging a battery		→
6	**Marble rolling down paper tube**		→
7	**Electric Heater** Plugged in		→
8	**Speaker** in Electric Radio		→
9	**Battery** attached to light bulb		→

Name:_____ Date: _____

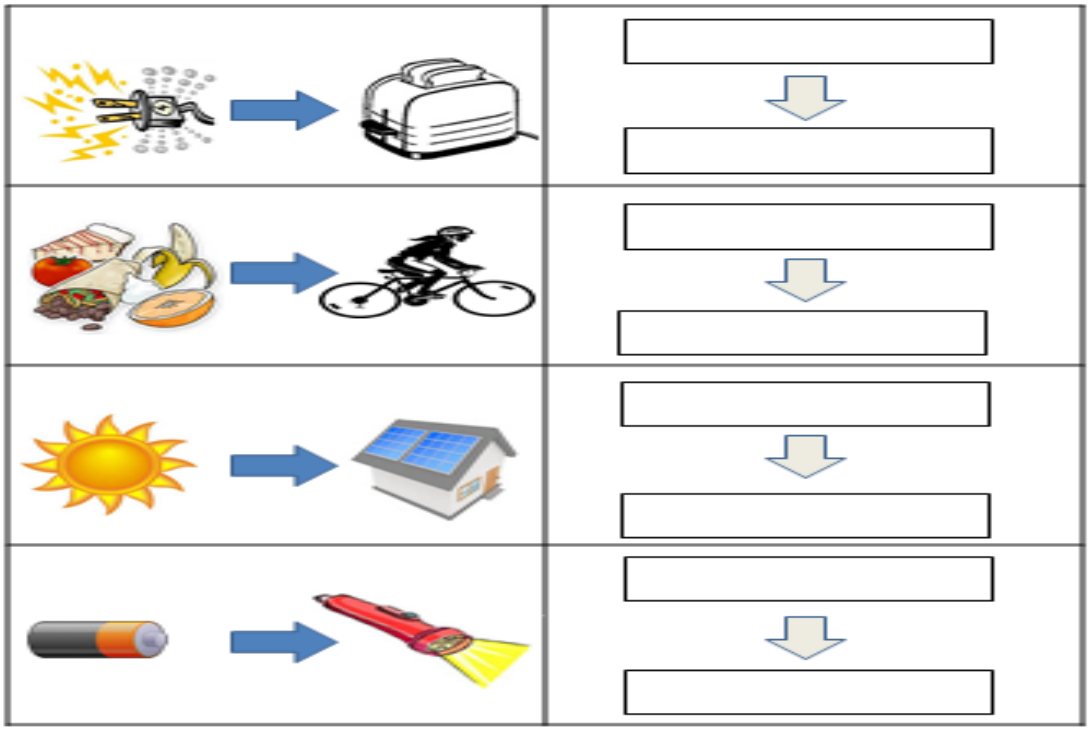

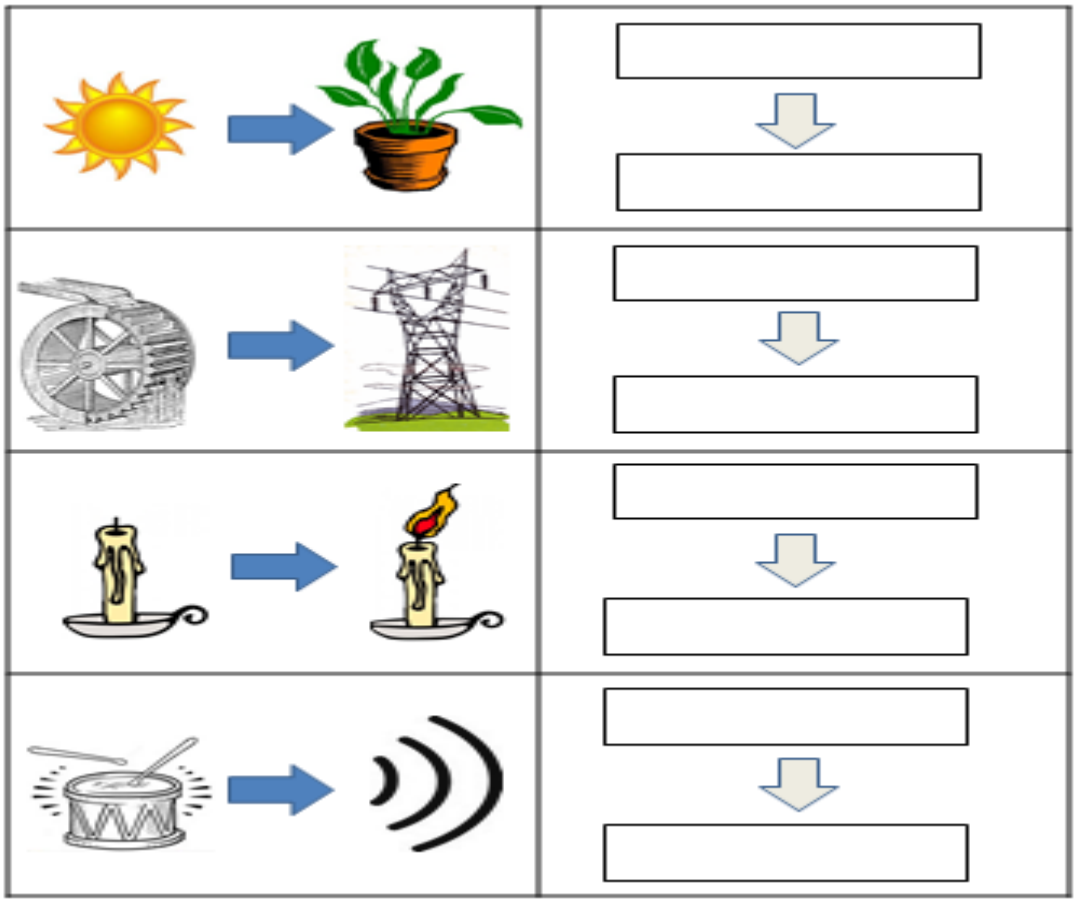

Energy Transformation Assessment